Doubling Machine

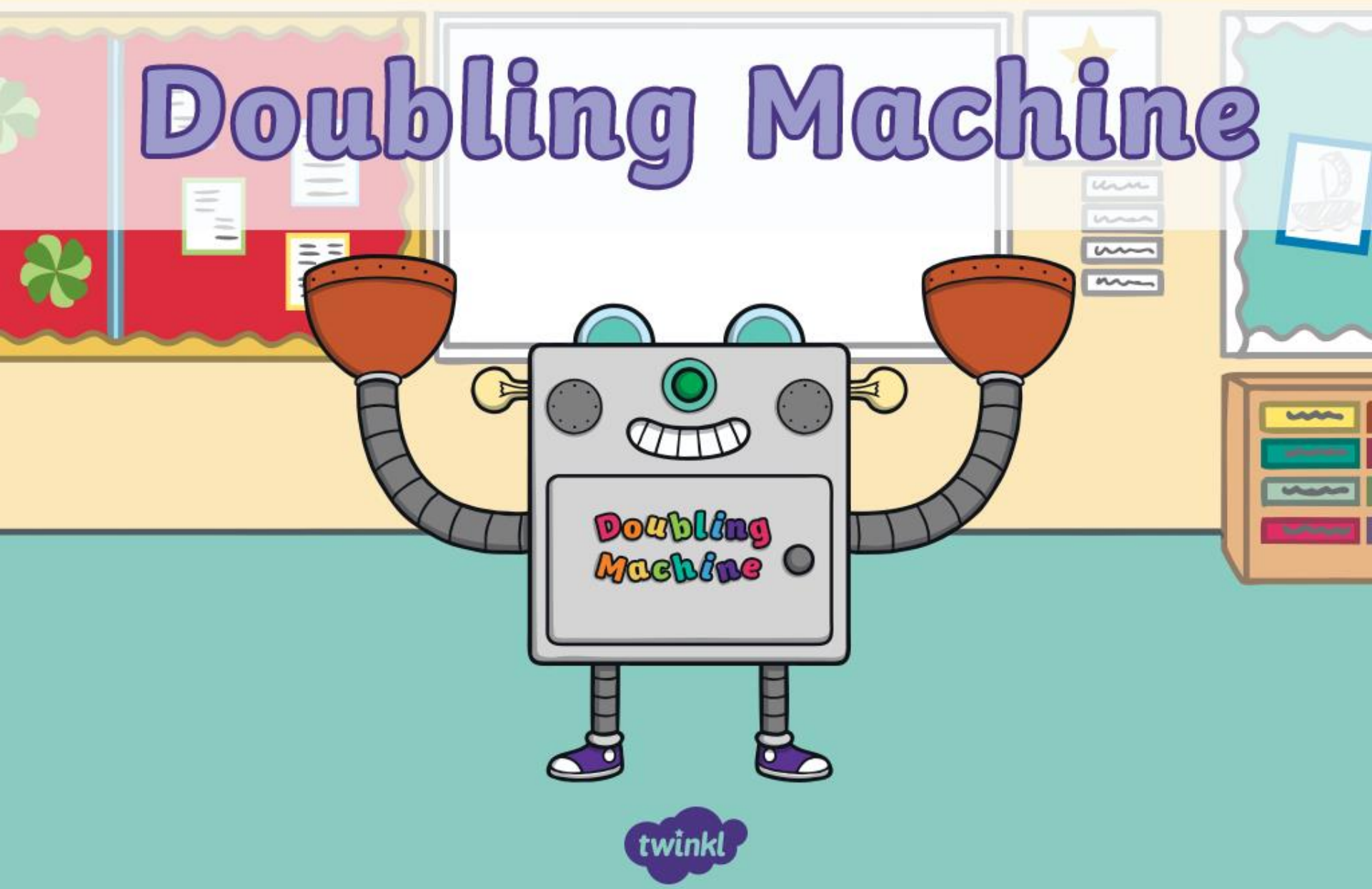

twinkl

twinkl
Quality Standard
Approved

Instructions

Beep! Beep!

Hello everyone! I am the doubling machine.

I love doubling things!

Can you give me some bricks to double?

Can you work out the answer?

Beep! Beep!

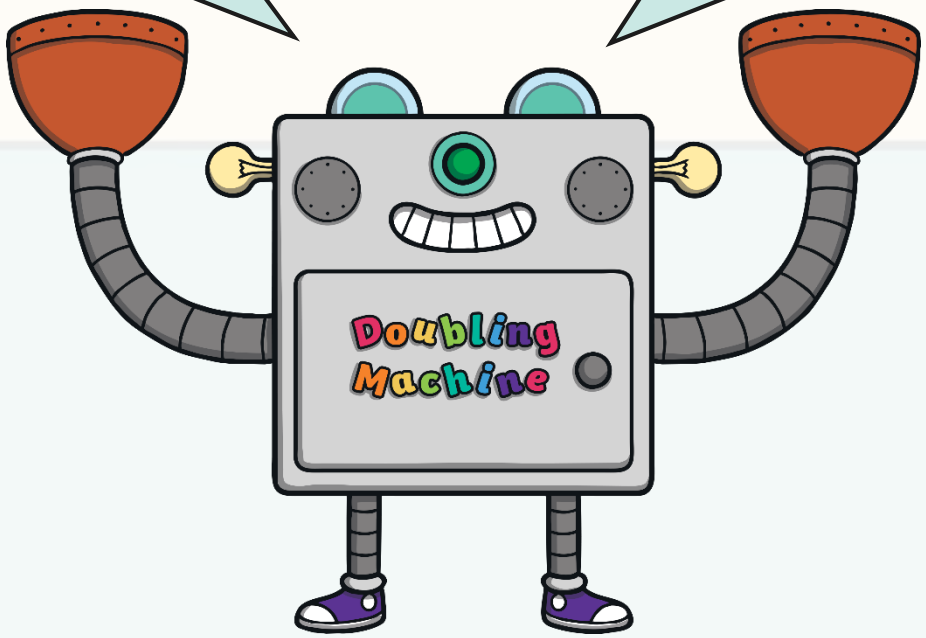

twinkl.com

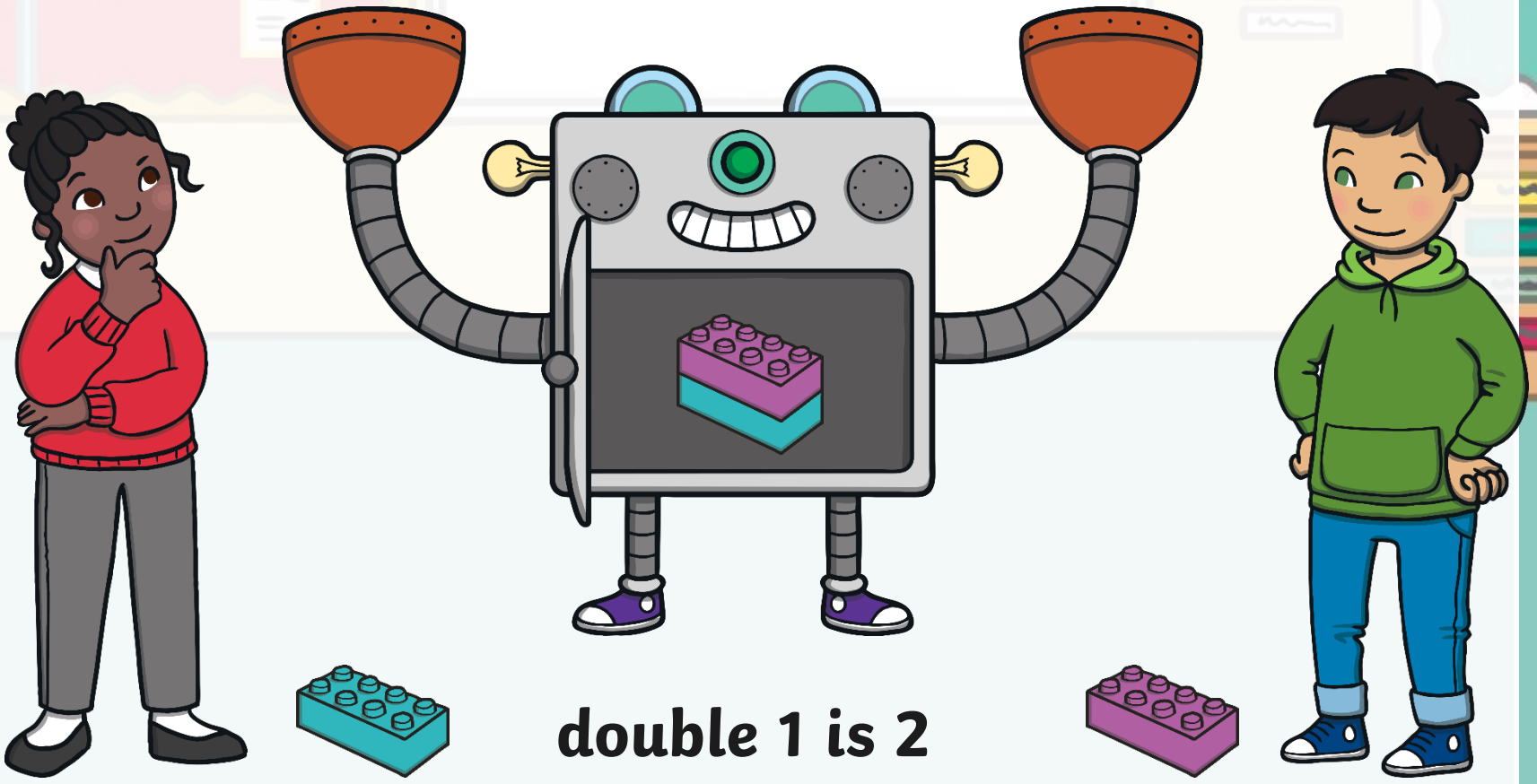

Click on the bricks to help Neeta and Karl place them into the doubling machine. Then, click the door to open the doubling machine and look inside!

double 1 is 2

twinkl.com

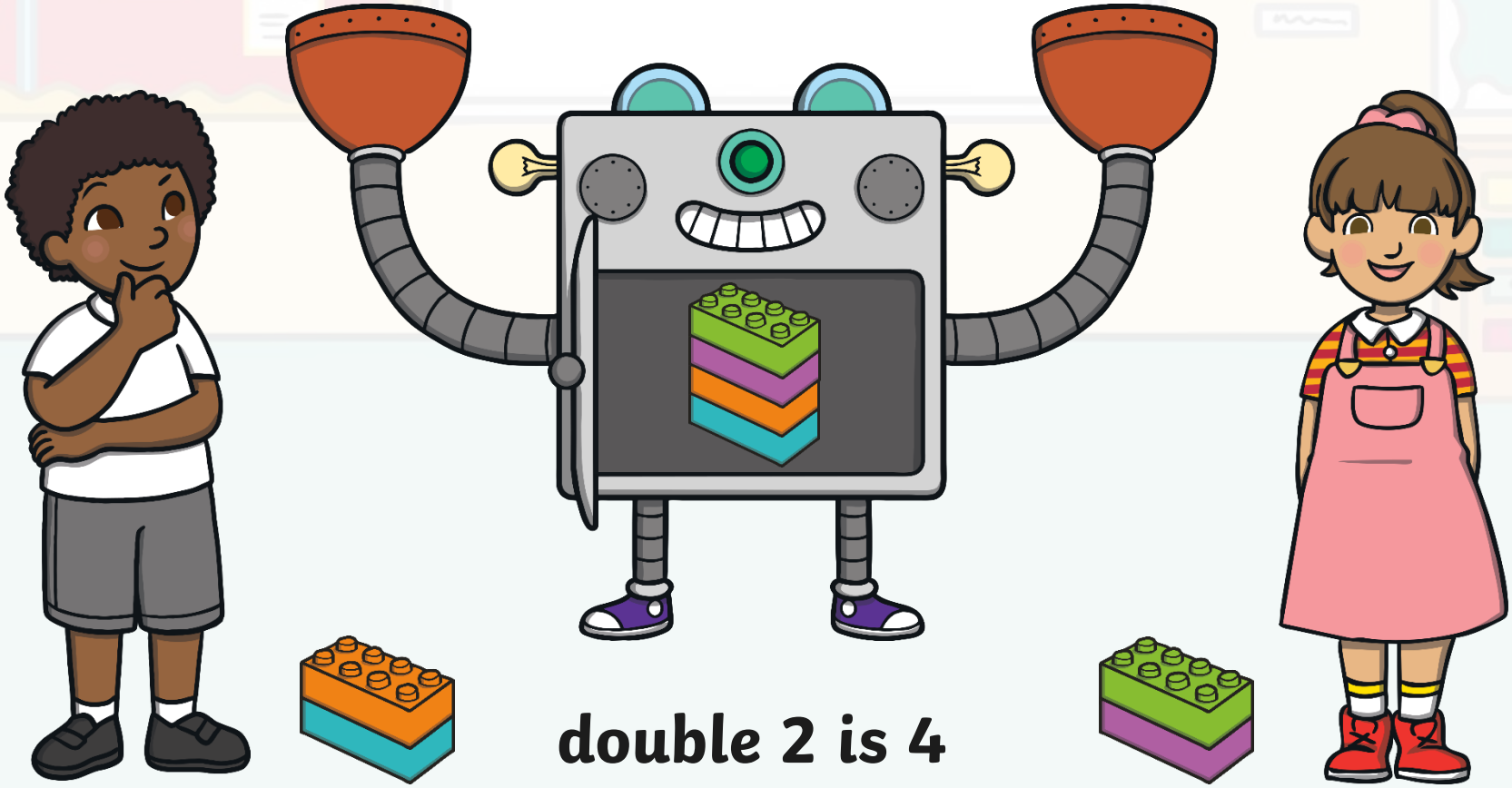

Click on the bricks to help Kajeen and Rita place them into the doubling machine. How many bricks are in the doubling machine? What is double 2?

double 2 is 4

twinkl.com

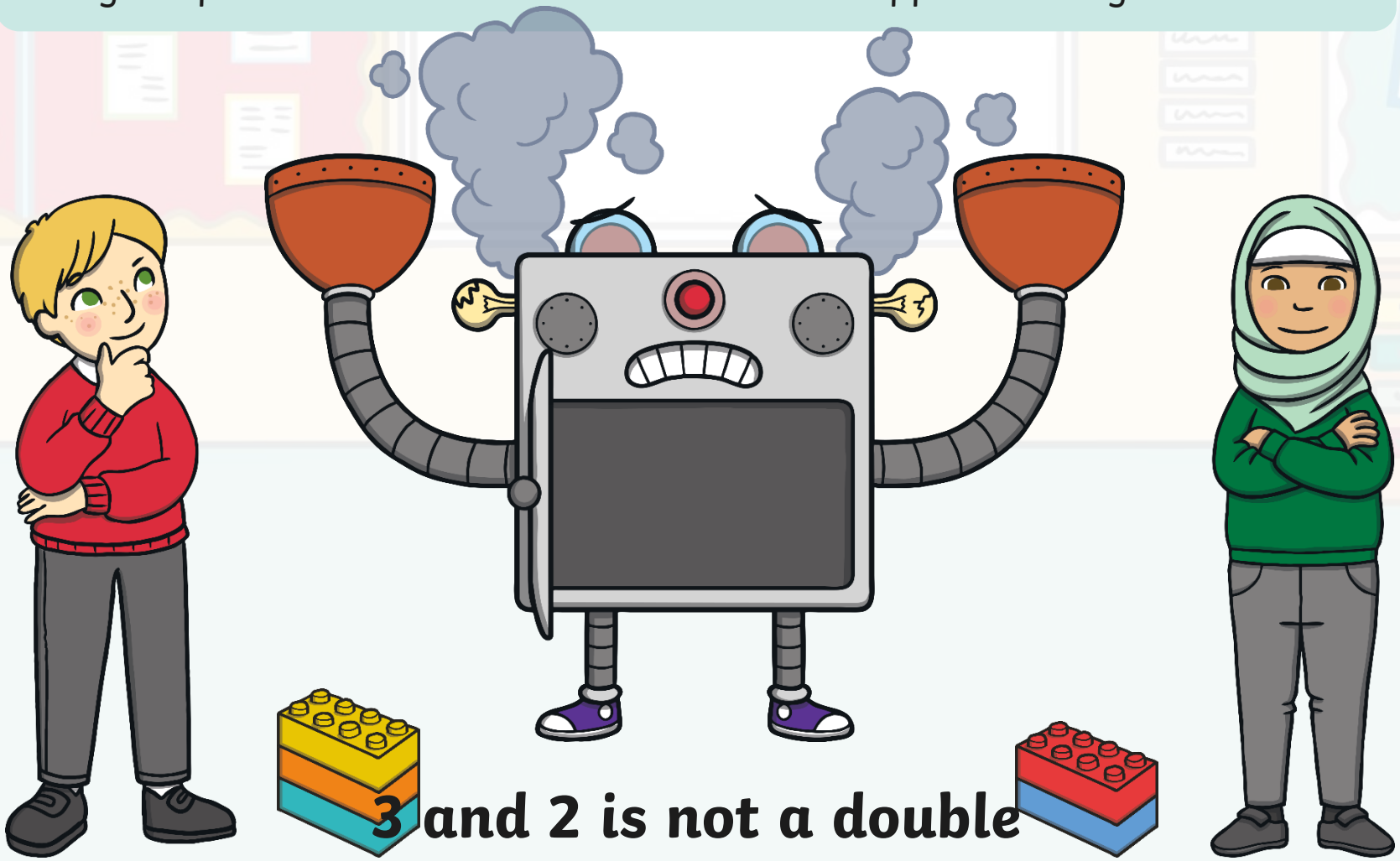

Click on the bricks to help Paul and Nadia place them into the doubling machine. Can you open the door and look inside? What happened? Why?

3 and 2 is not a double

twinkl.com

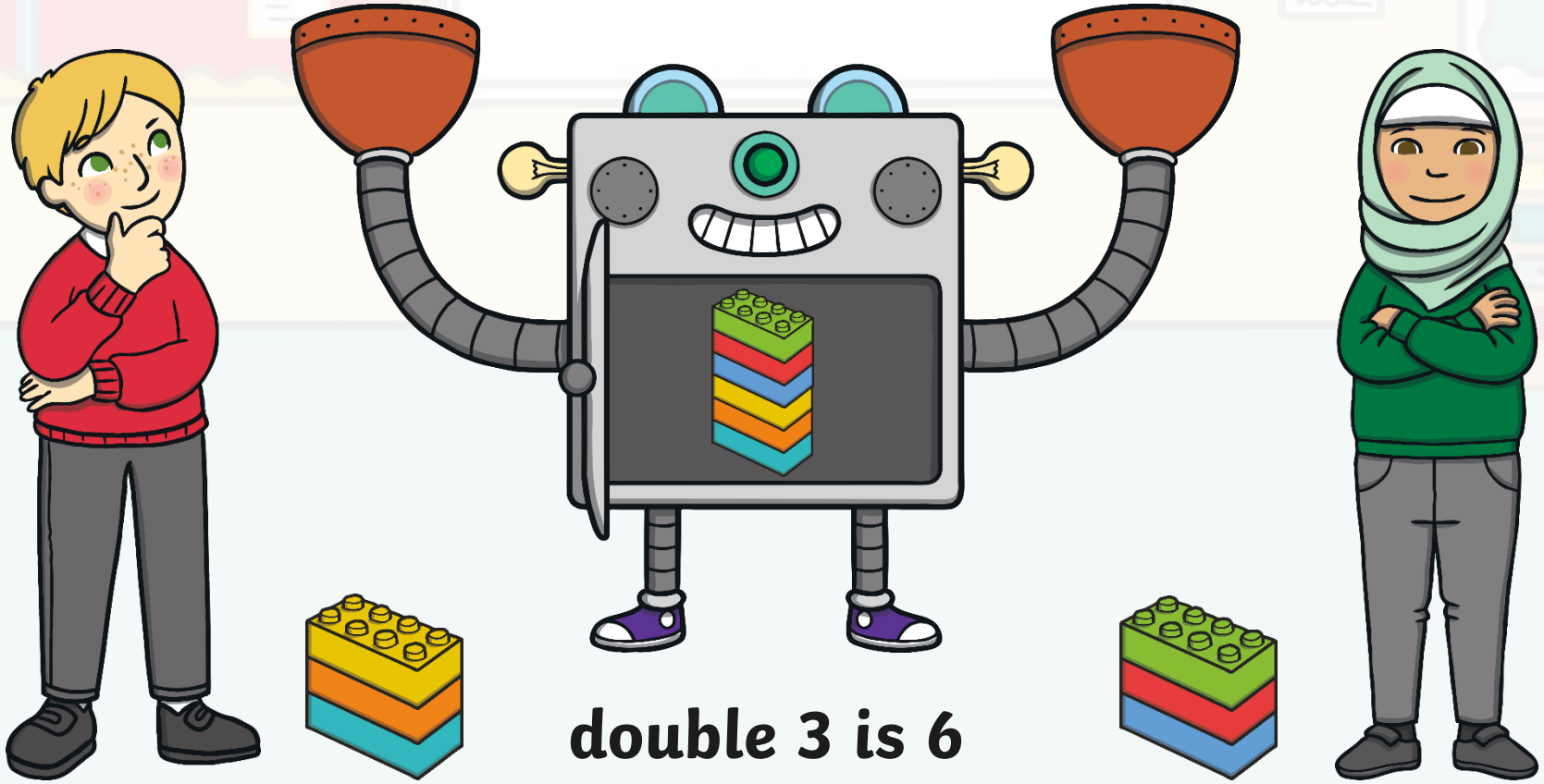

Click on the bricks to help Paul and Nadia to try again.
What is double 3? Can you check by counting the bricks inside the doubling machine?

double 3 is 6

twinkl.com

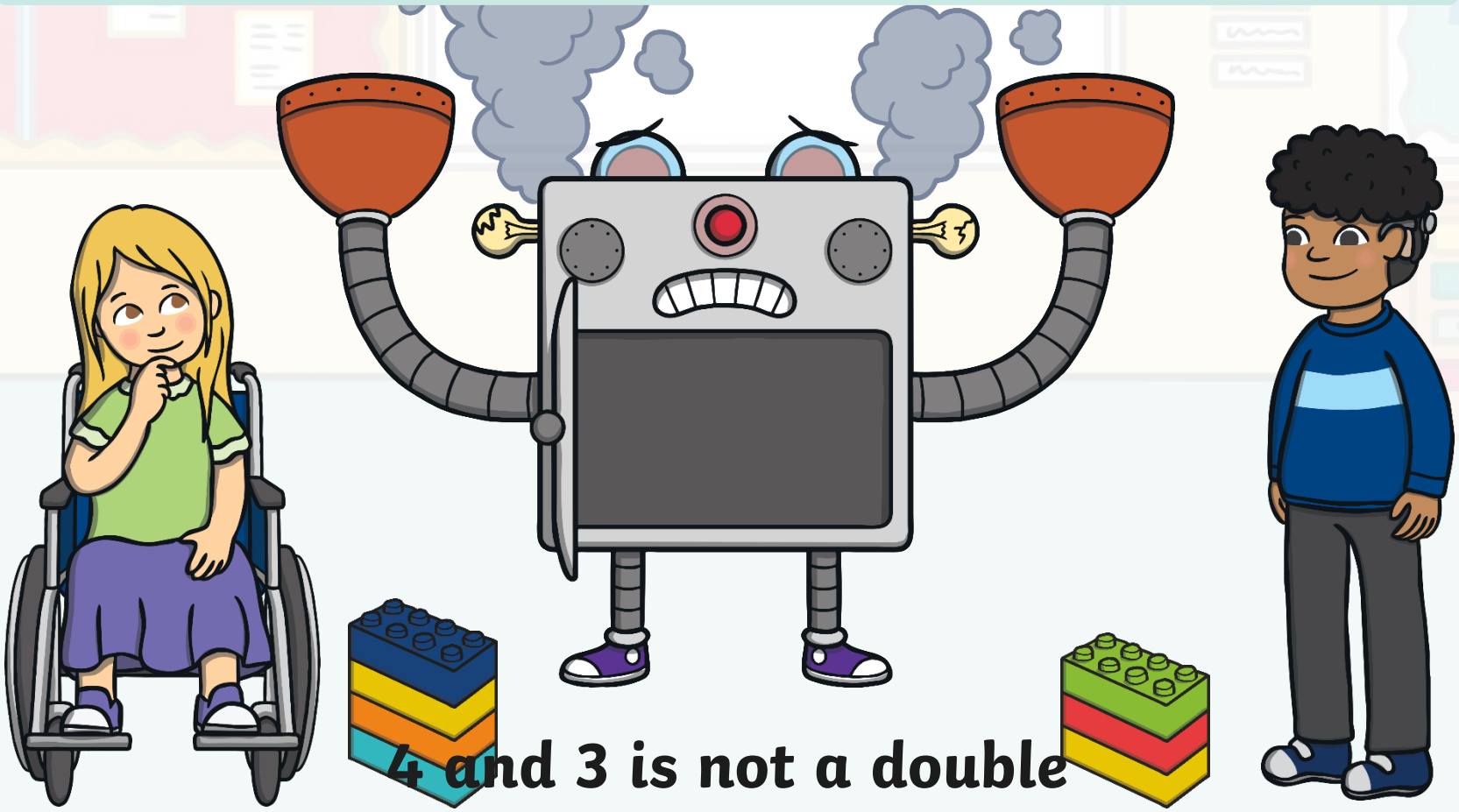

Click on the bricks to help Anna and Felix place them into the doubling machine. Can you tell a friend what happened?

How many bricks should Felix place into the machine to make a double?

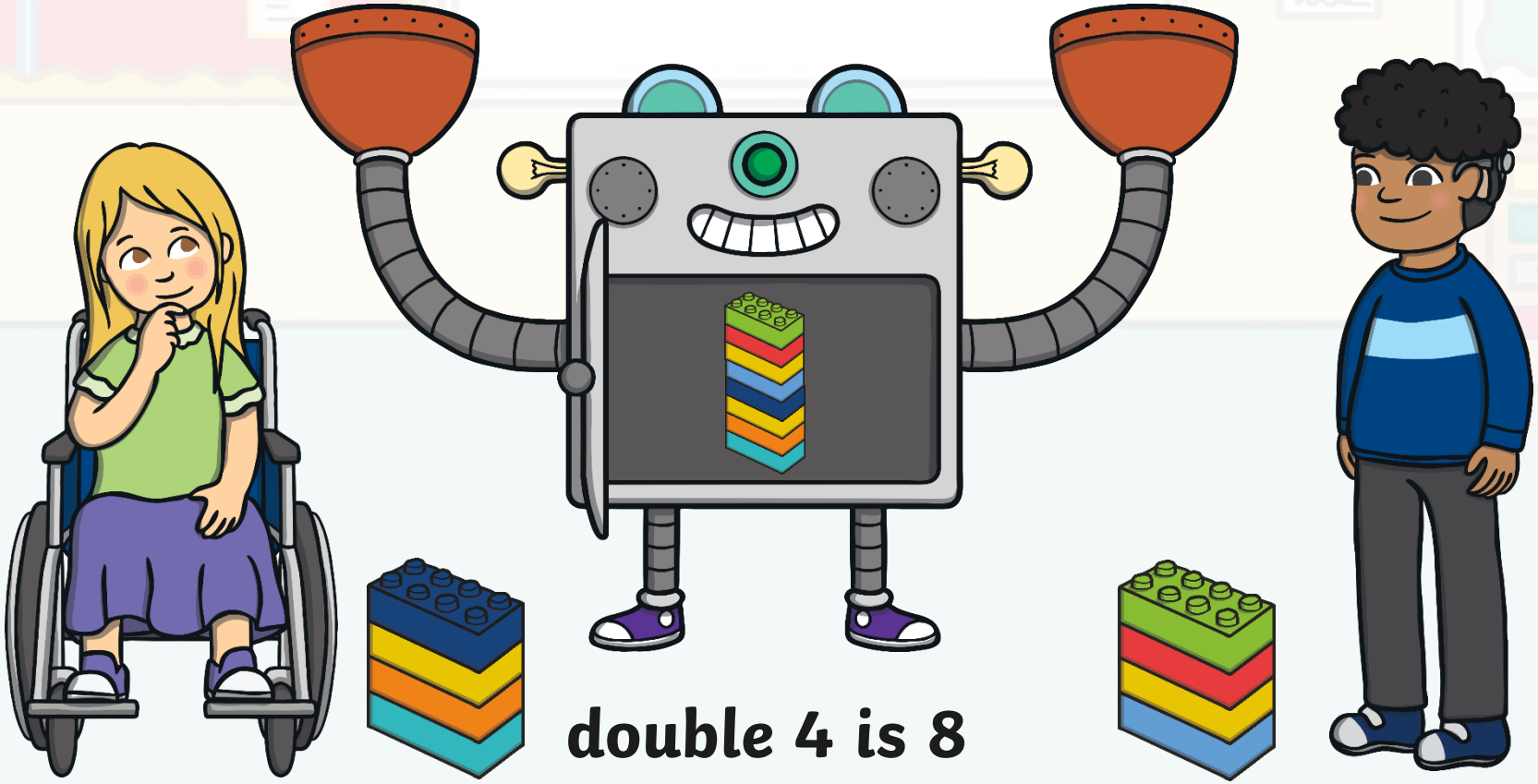

4 and 3 is not a double

twinkl.com

Click on the bricks to help Anna and Felix try again.
Can you show a friend double 4 using your fingers? What is the answer?

double 4 is 8

twinkl.com

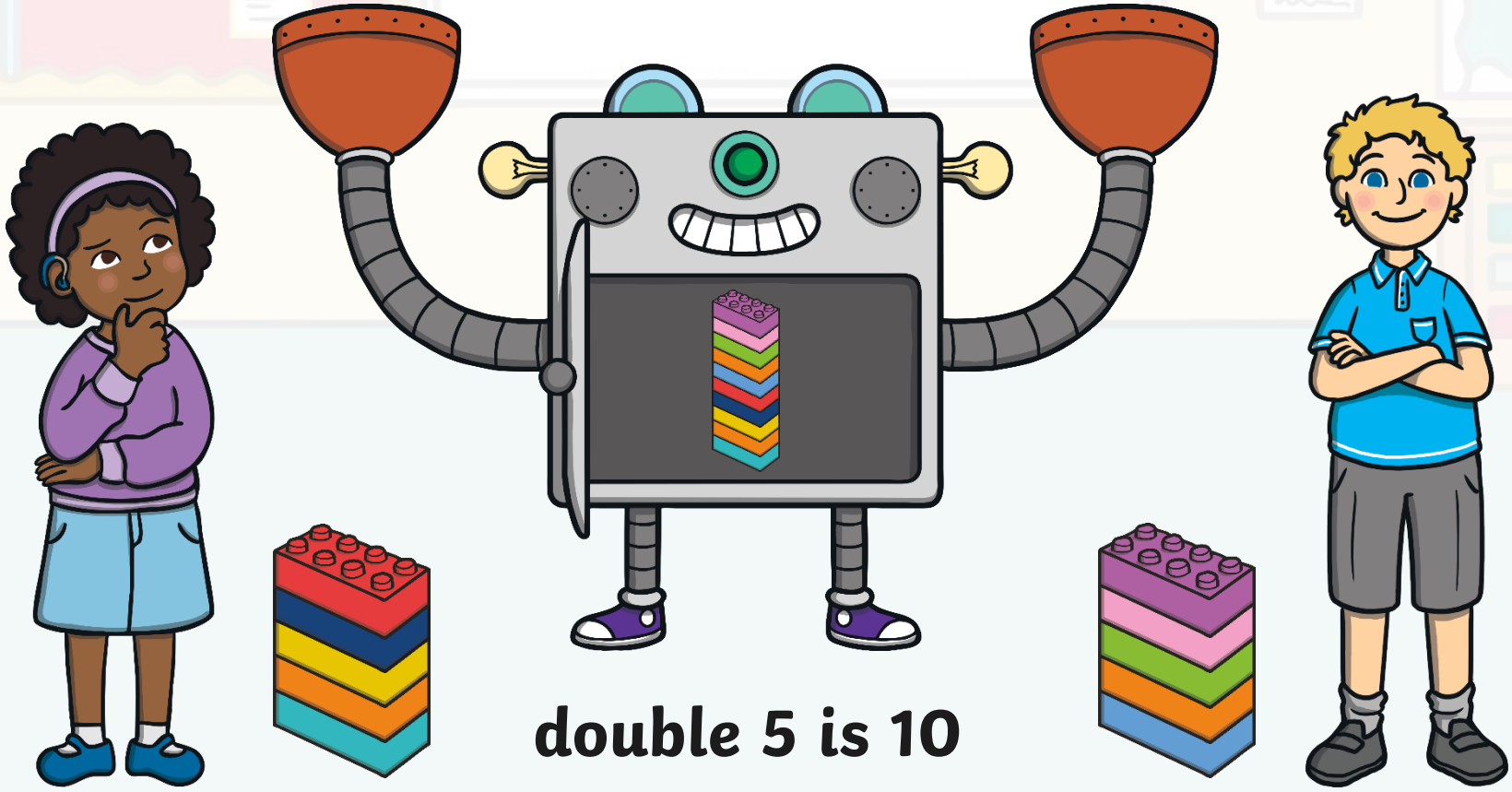

Click on the bricks to help Nadifa and Noah place them into the doubling machine.
What is double 5? If you and a friend both hold up 5 fingers, how many are there altogether?

double 5 is 10

twinkl.com

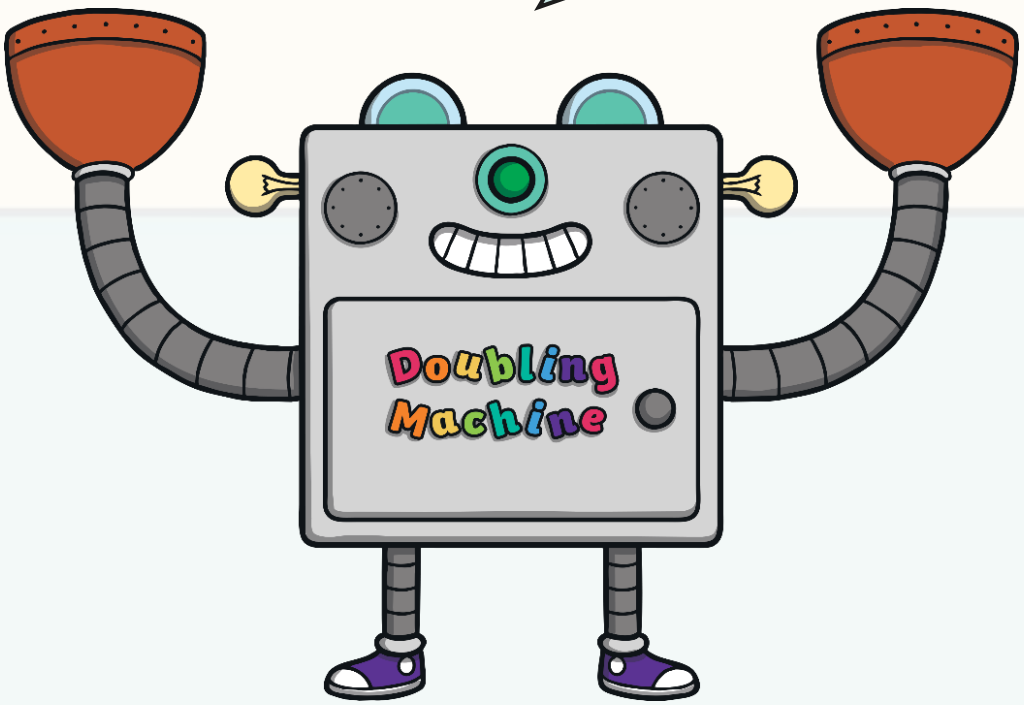

Thank you for helping me work out all these doubles.
Look at all the doubles we found – can you spot any patterns?

double **1** is **2**

double **2** is **4**

double **3** is **6**

double **4** is **8**

double **5** is **10**

twinkl.com

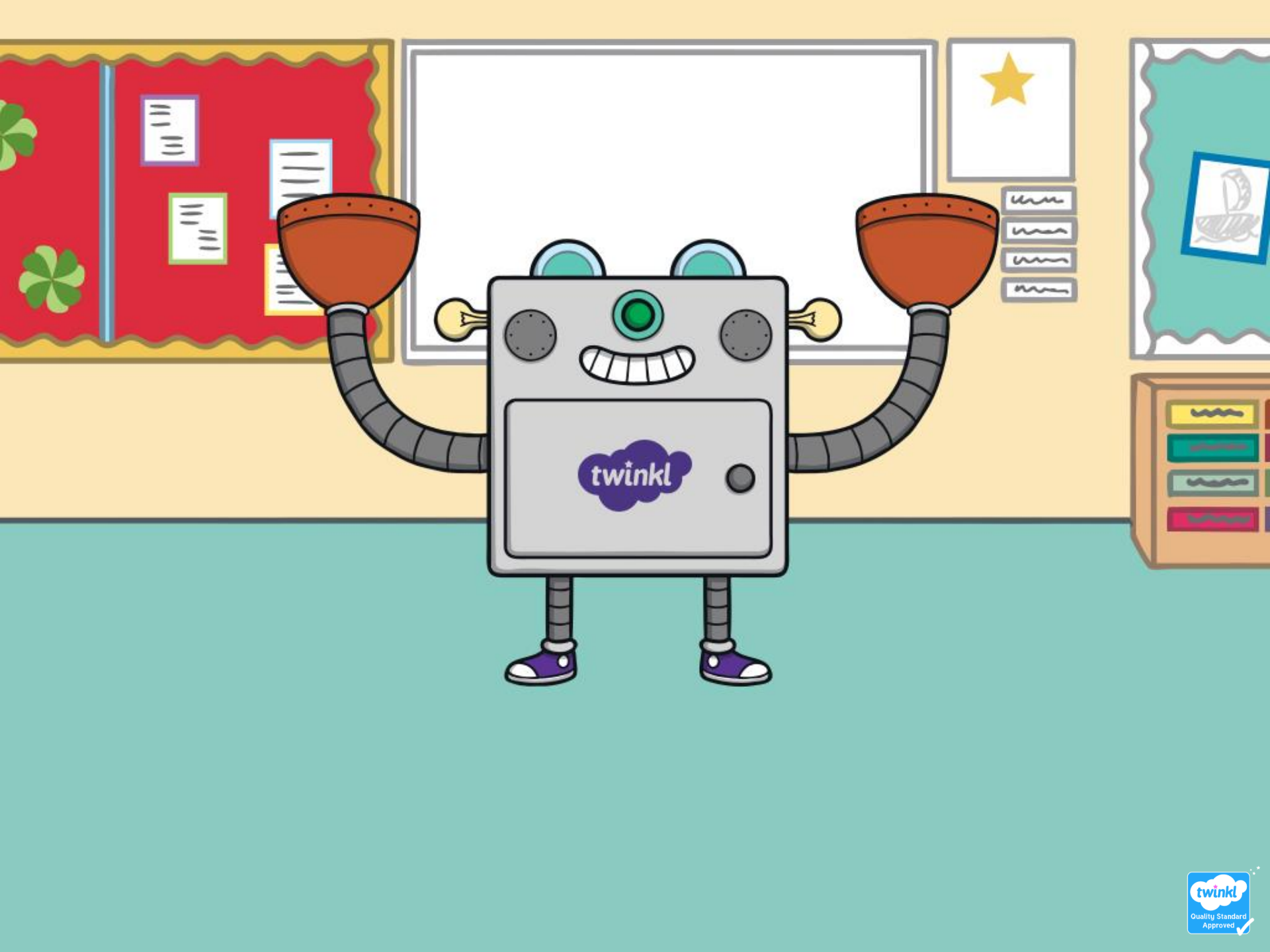

twinkl
Quality Standard
Approved